Date .....

1 - Écris les nombres dictés :

● ☐ ♥ ☐ ⬆ ☐ ☾ ☐ ■ ☐ ▲ ☐ ★ ☐ ◆ ☐

2 -

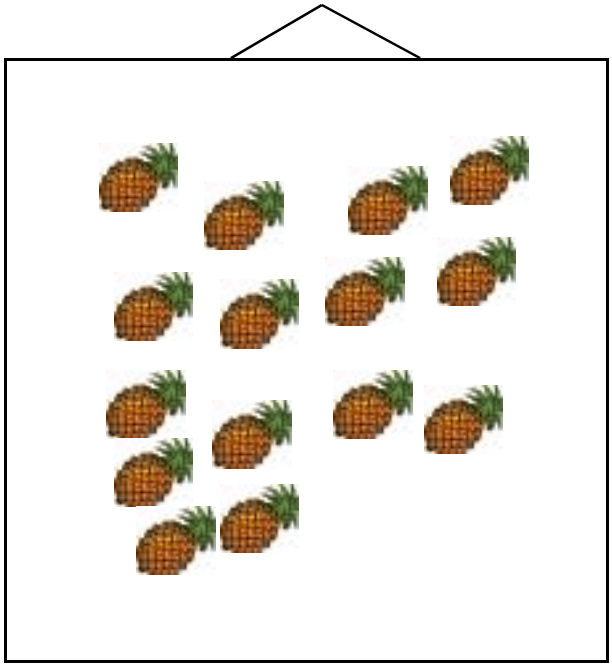

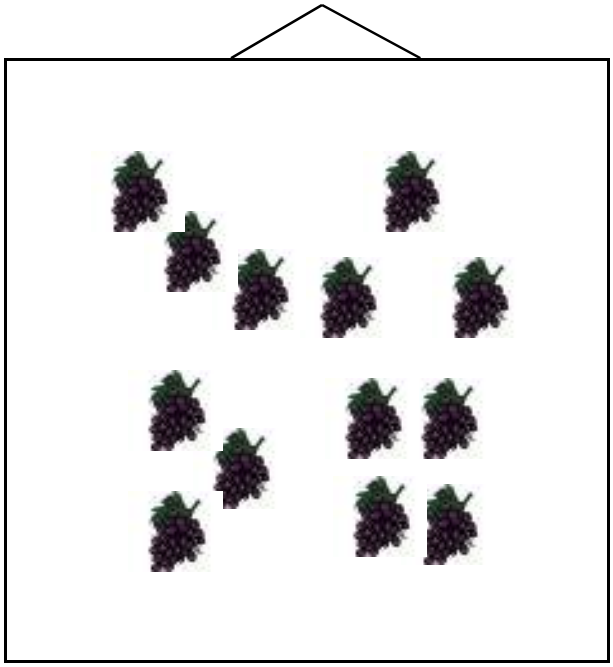

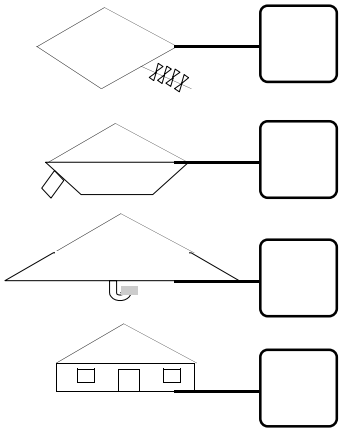

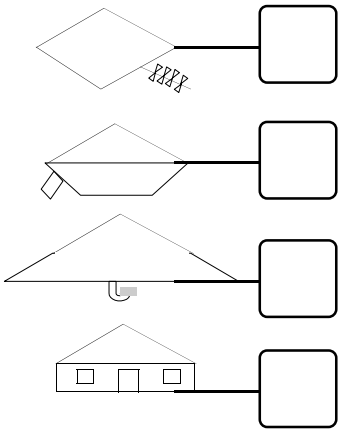

Écris le nombre de fruits cachés :

3 - Relie les opérations qui ont le même résultat :

6 + 10 6 + 8 9 + 4 6 + 5

7 + 7 9 + 7 9 + 2 8 + 5

4 + 7 9 + 5 8 + 8 6 + 7