**1 -**

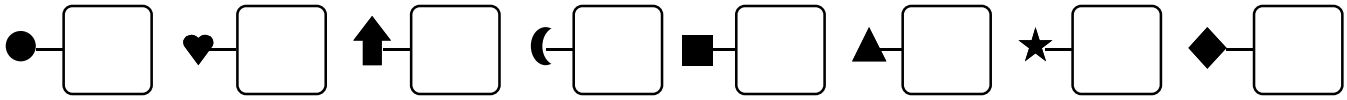

**<u>Écris</u>** les nombres dictés :

Date ……

**2 -**

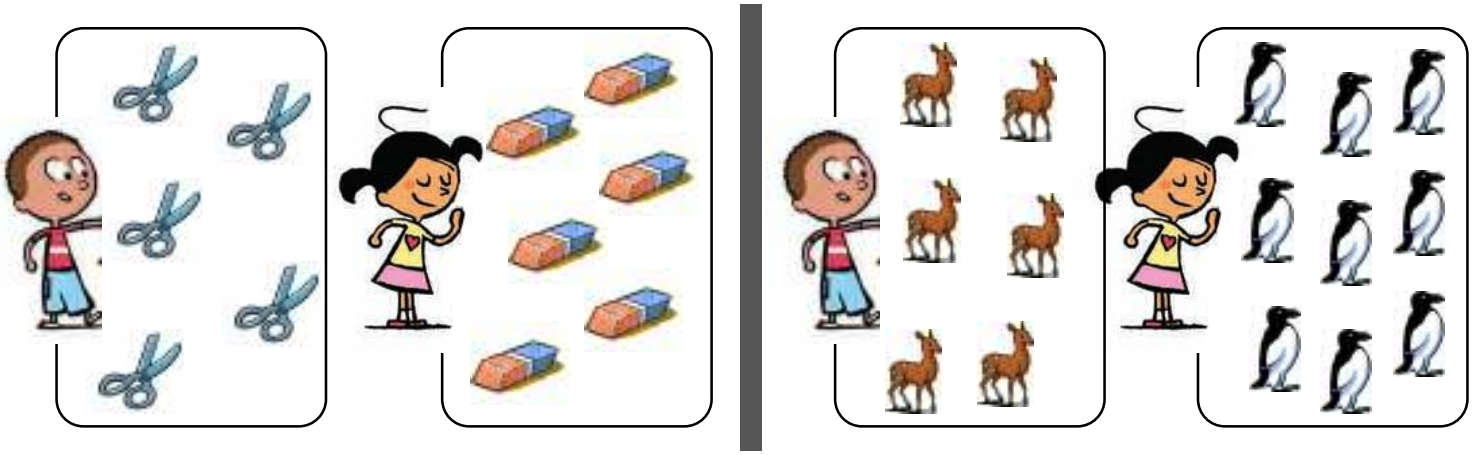

**<u>Entoure</u>** la carte qui a le **<u>plus</u>** de dessins :

**3 -**

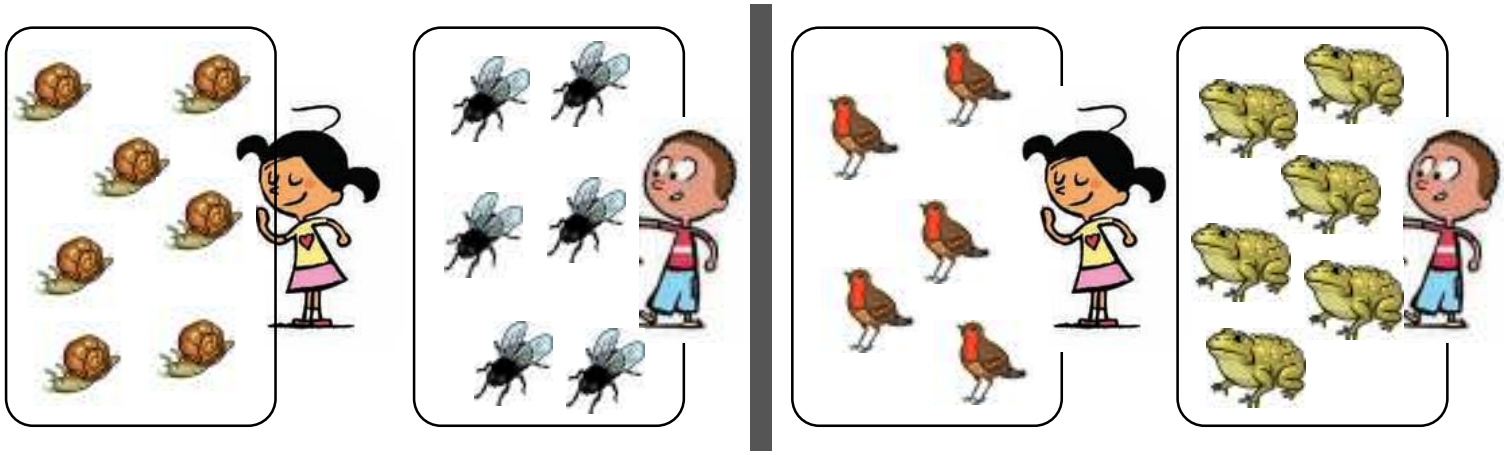

**<u>Entoure</u>** la carte qui a le **<u>moins</u>** de dessins :

**4 -**

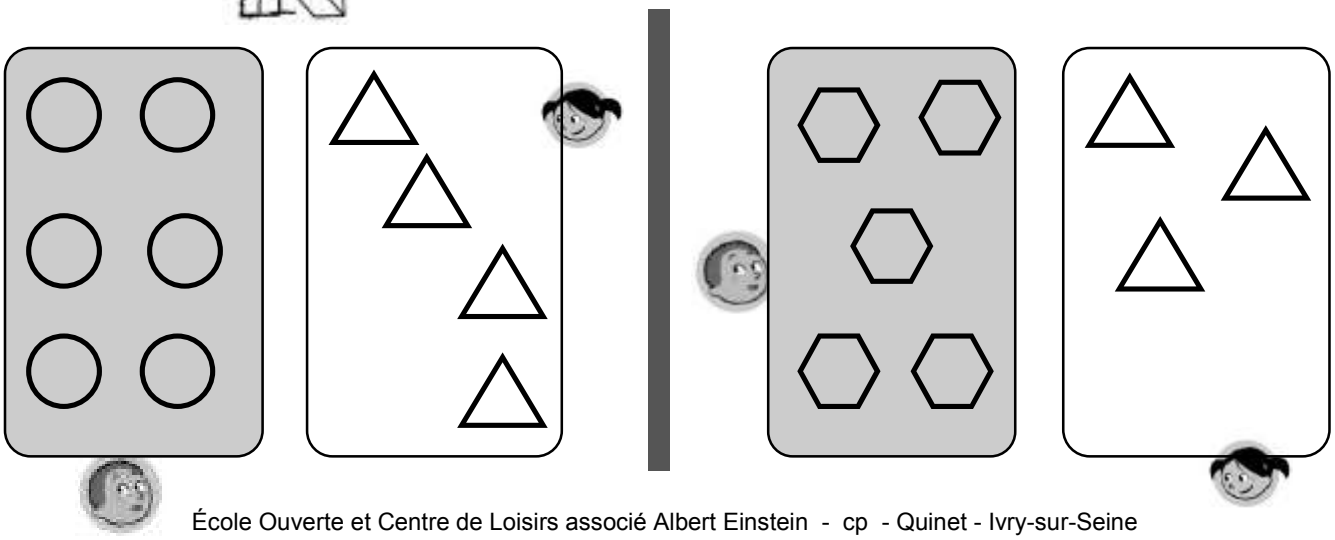

**<u>Dessine</u>** les triangles qui manquent pour avoir autant de dessins :